CREATING CLOCKS ***ANSWERS***

DRAW THE CLOCK HANDLES FOR THE TIME SHOWN BELOW EACH CLOCK.

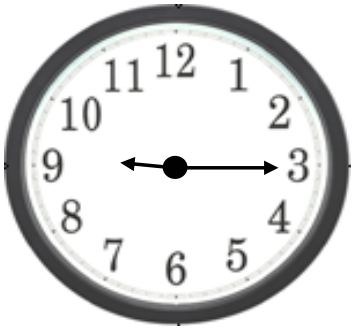	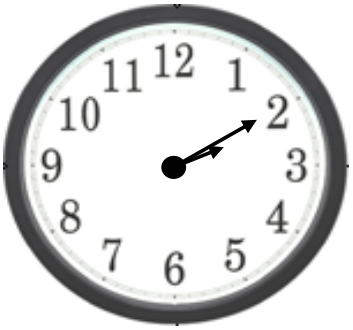	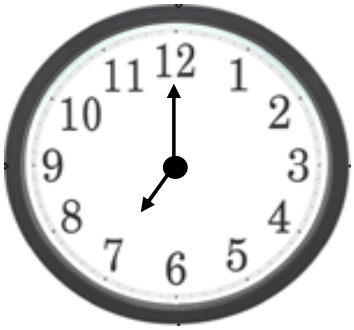
9 : 15	2 : 10	7 : 00

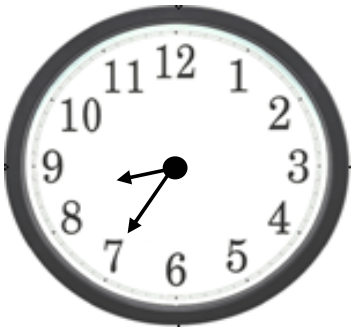	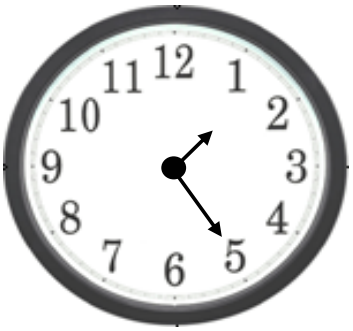	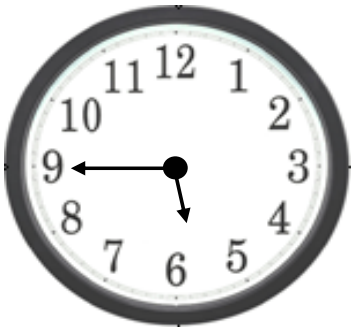
8 : 35	1 : 25	5 : 45

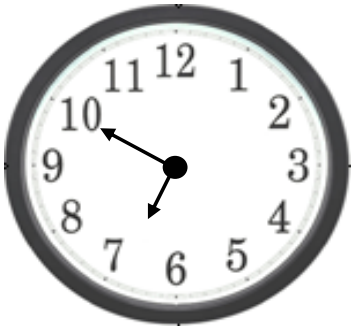	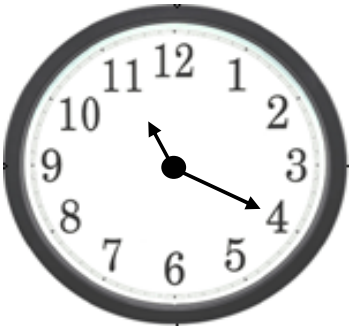	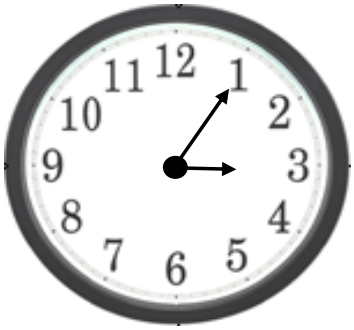
6 : 50	11 : 20	3 : 05