BASIC FRACTIONS PRACTICE SHEET - A

NAME:

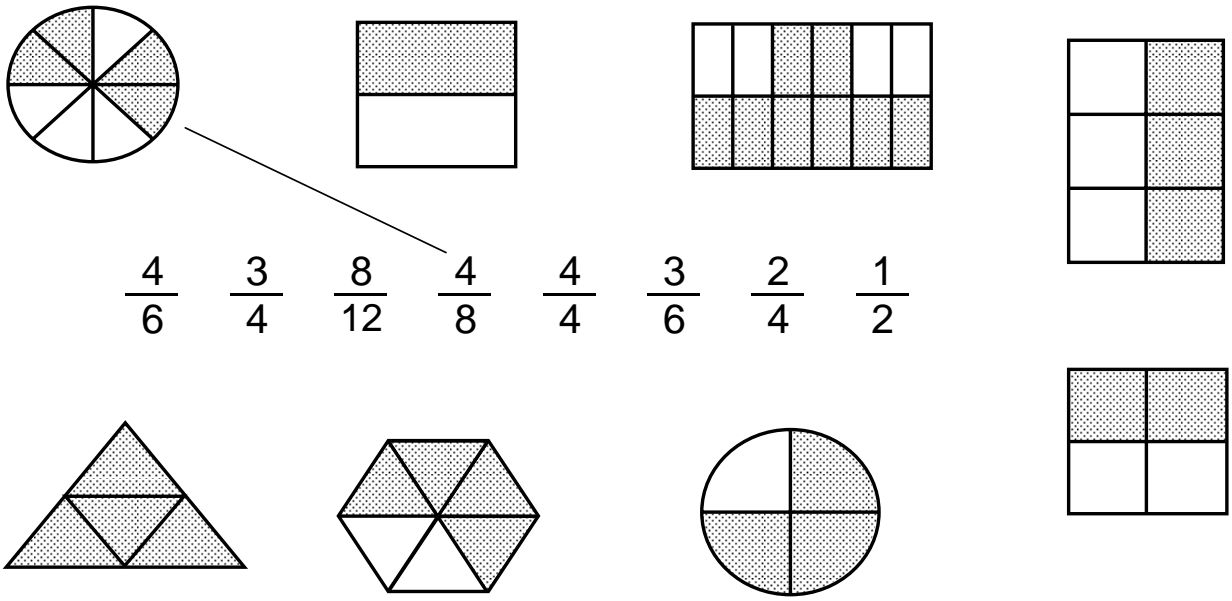

DRAW A LINE TO THE FRACTIONS THAT ARE EQUAL

$\frac{4}{6}$ $\frac{3}{4}$ $\frac{8}{12}$ $\frac{4}{8}$ $\frac{4}{4}$ $\frac{3}{6}$ $\frac{2}{4}$ $\frac{1}{2}$

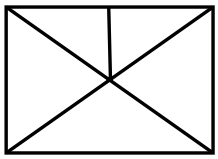

ARE THESE FRACTIONS?

YES OR NO

WHY? _____

_____

_____

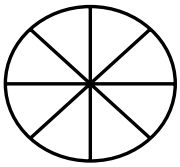

YES OR NO

WHY? _____

_____

_____

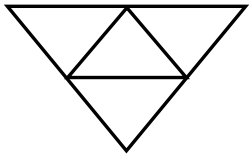

YES OR NO

WHY? _____

_____

_____

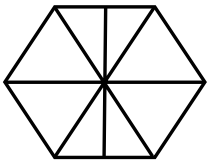

YES OR NO

WHY? _____

_____

_____

SHADE IN THE FRACTION

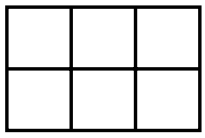

$\frac{2}{6}$ OF THE RECTANGLE

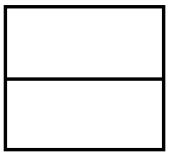

$\frac{1}{2}$ OF THE SQUARE

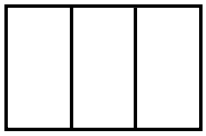

$\frac{1}{3}$ OF THE RECTANGLE

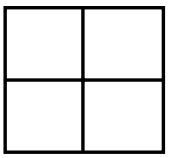

$\frac{3}{4}$ OF THE SQUARE

BASIC FRACTIONS PRACTICE SHEET - B

NAME:

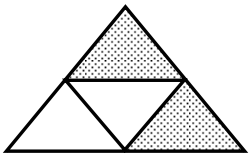

$\frac{2}{4}$ IS SHADED.

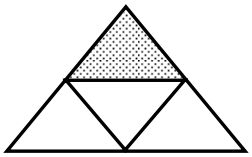

____ IS SHADED.

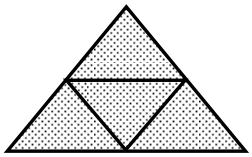

____ IS SHADED.

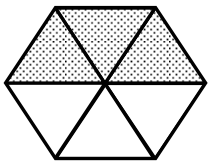

____ IS SHADED.

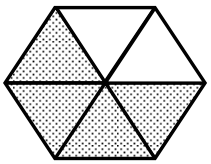

____ IS SHADED.

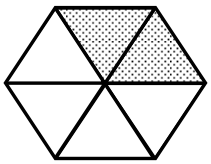

____ IS SHADED.

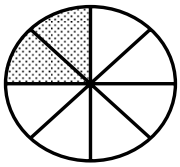

____ IS **NOT** SHADED.

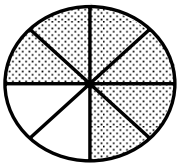

____ IS **NOT** SHADED.

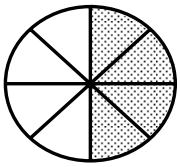

____ IS **NOT** SHADED.

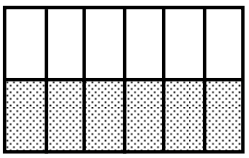

____ IS **NOT** SHADED.

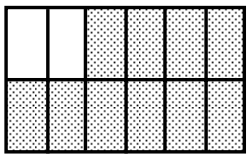

____ IS **NOT** SHADED.

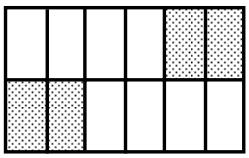

____ IS **NOT** SHADED.

BASIC FRACTIONS PRACTICE SHEET - C

NAME:

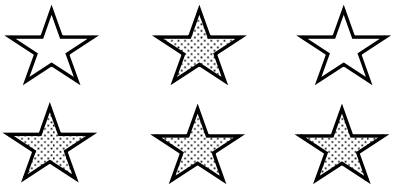

____ ARE **NOT** SHADED.

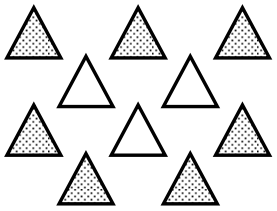

____ ARE **NOT** SHADED.

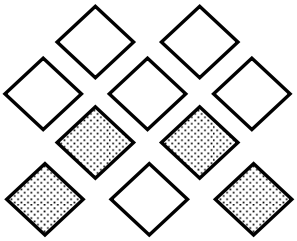

____ ARE **NOT** SHADED.

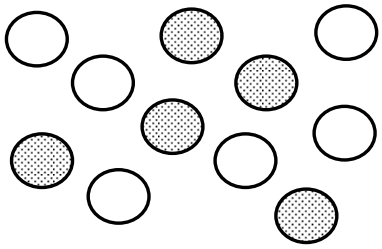

____ ARE SHADED.

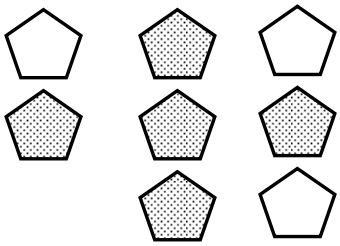

____ ARE SHADED.

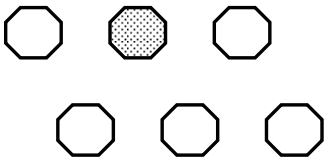

____ ARE SHADED.

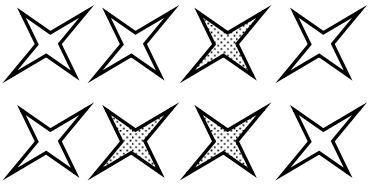

____ ARE **NOT** SHADED.

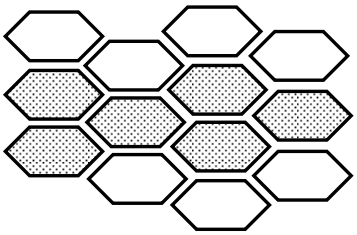

____ ARE **NOT** SHADED.

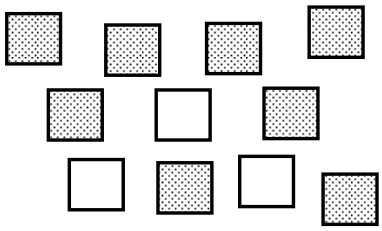

____ ARE **NOT** SHADED.

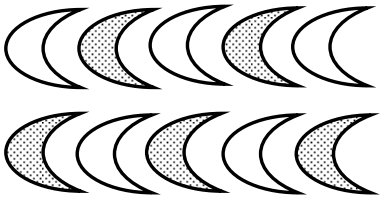

____ ARE SHADED.

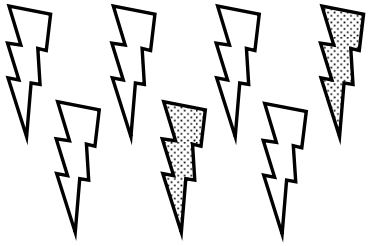

____ ARE SHADED.

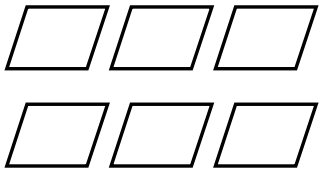

____ ARE SHADED.