GREATEST COMMON FACTOR

NAME:

ANSWER, FIND, AND SHADE

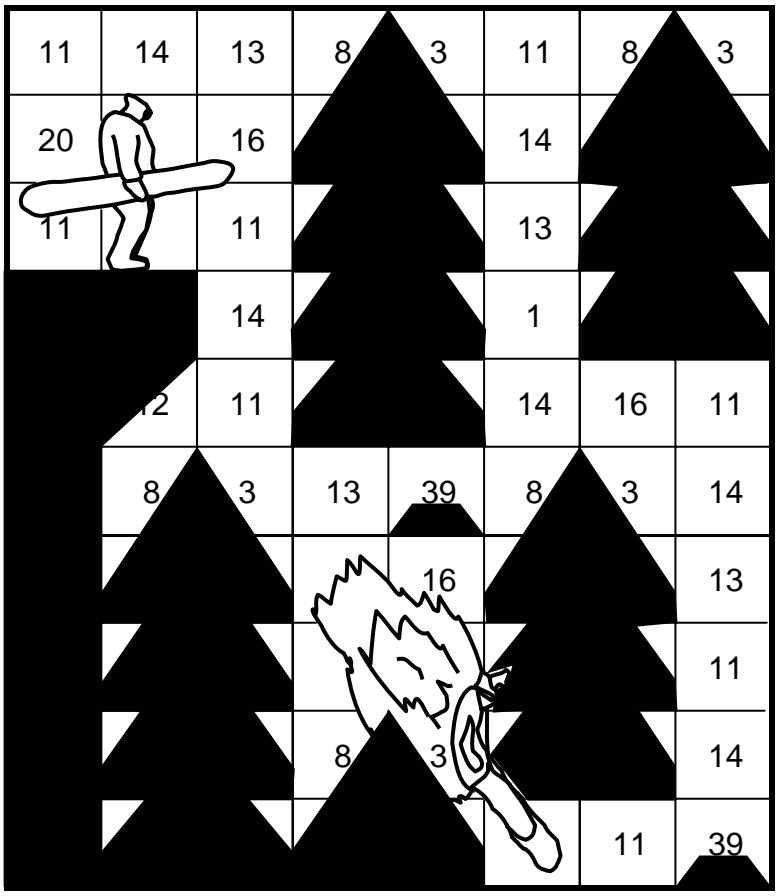

FIND THE GREATEST COMMON FACTOR FOR EACH SET (GCF).

A. 12, 16

4

B. 36, 63

9

C. 117, 78

39

D. 25, 45

5

E. 213, 303, 123

3

F. 30, 50

10

G. 60, 6, 18

6

H. 42, 49, 14

7

I. 12, 144, 36

12

J. 40, 64

8

K. 126, 90, 54

18

L. 135, 105, 165

15

M. 6, 12, 16

2